WFOŚiGW W OLSZTYNIE
NARODOWY FUNDUSZ OCHRONY ŚRODOWISKA i GOSPODARKI WODNEJ
„Korzystamy z dofinansowania Wojewódzkiego Funduszu Ochrony Środowiska i Gospodarki Wodnej w Olsztynie”

# KARTA PRACY: Energia a środowisko

## KLASY I–III SP

### Zadanie 1.

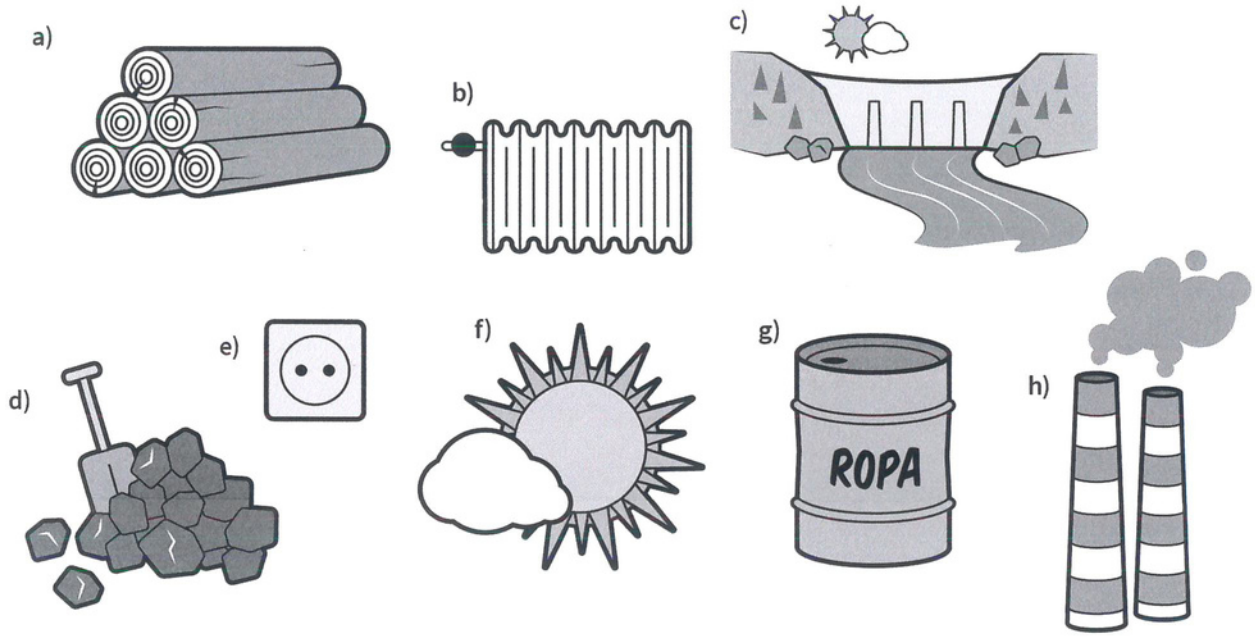

Otocz pętla obrazki przedstawiające źródła energii.

### Zadanie 2.

Rozwiąż rebusy.

1)

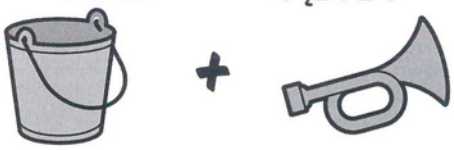

~~DRO~~ + ~~ĄBKA~~

2)

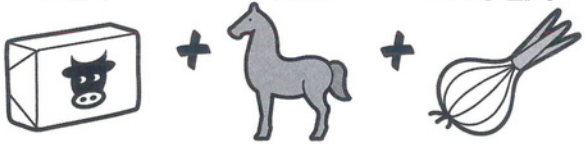

~~MA~~ + ~~KO~~ + ~~BULA~~

3)

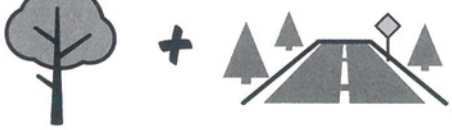

~~DRZE~~ + ~~ROG~~

4)

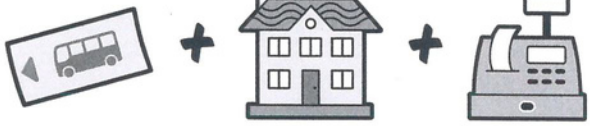

~~LET~~ + ~~D~~ + ~~K~~

5)

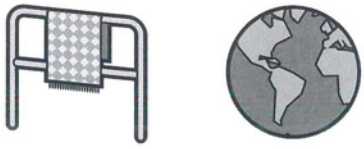

WNĘ + ~~PAK~~ + ~~A~~

„Korzystamy z dofinansowania Wojewódzkiego Funduszu Ochrony Środowiska i Gospodarki Wodnej w Olsztynie”

**Zadanie 3.**

Przy obrazkach przedstawiających źródła energii wstaw w pustych kratkach odpowiedni znak.

**Źródła energii:** ✔ **odnawialne** ✘ **nieodnawialne**

a) ☐

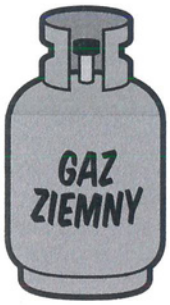


b) ☐

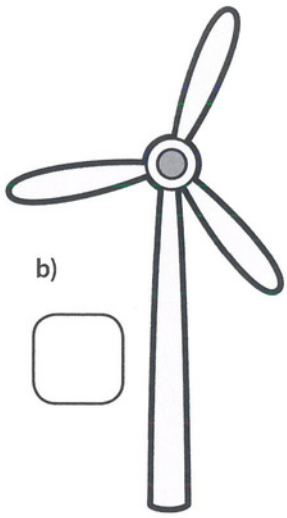

c) ☐

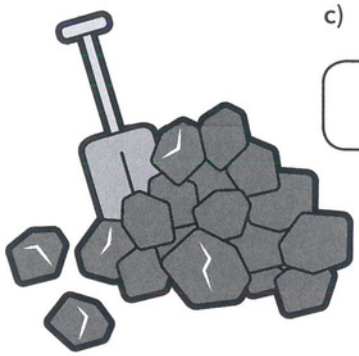

d) ☐

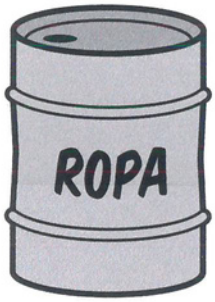


e) ☐

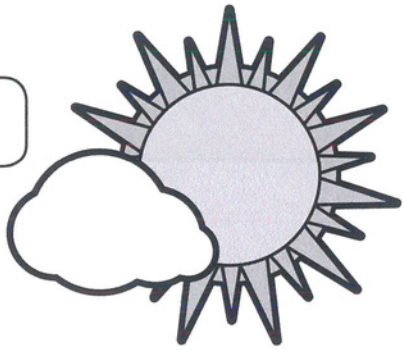

f) ☐

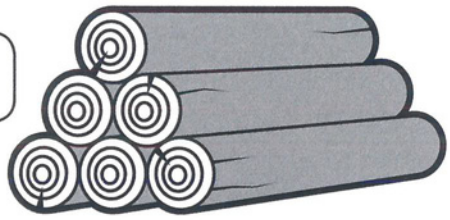

h) ☐

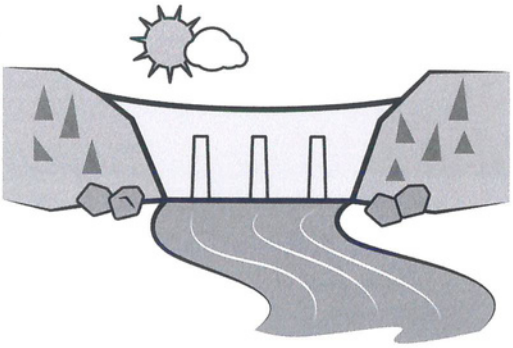

g) ☐

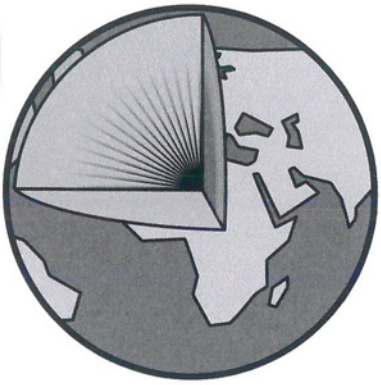